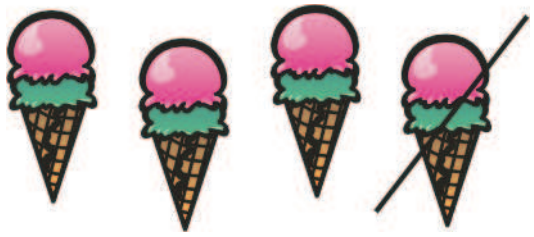

4 - 1 = _____

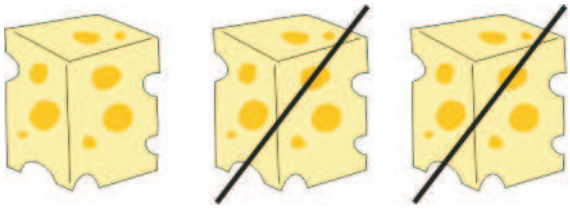

3 - 2 = _____

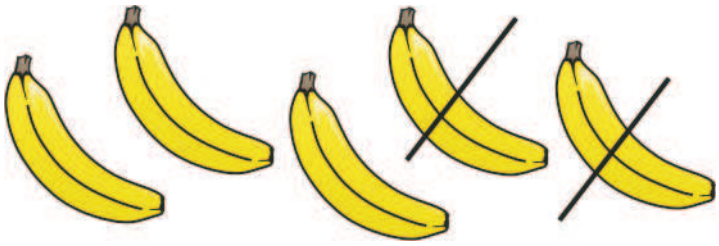

5 - 2 = _____

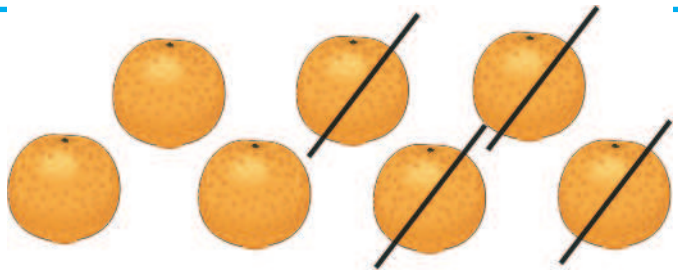

7 - 4 = _____

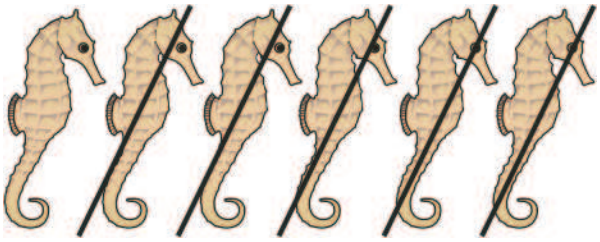

6 - 5 = _____

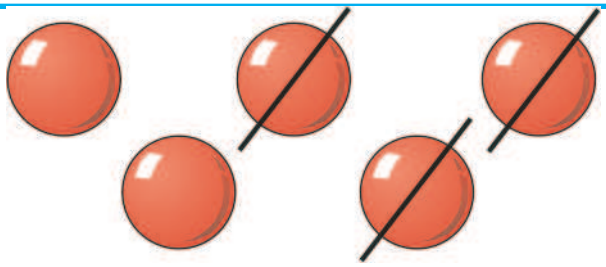

5 - 3 = _____